Naming Fractions

Name:

Determine which letter best describes the shaded portion.

1)

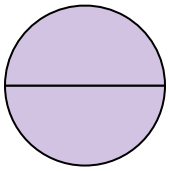

A. two-halves
B. four-fourths
C. two-fourths

2)

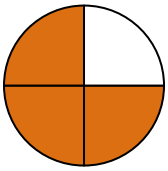

A. one-half
B. two-fourths
C. three-quarters

3)

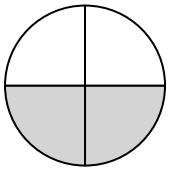

A. two-halves
B. three-fourths
C. two-fourths

4)

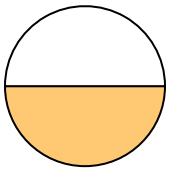

A. one-half
B. one-fourth
C. two-halves

5)

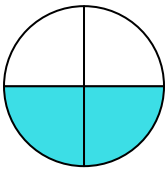

A. one-quarter
B. two-quarters
C. two-halves

6)

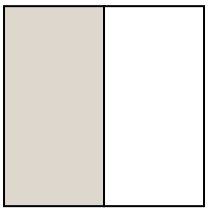

A. one-half
B. one-quarter
C. four-fourths

7)

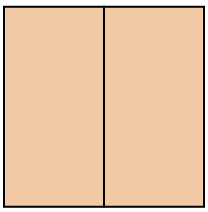

A. two-halves
B. three-quarters
C. one-fourth

8)

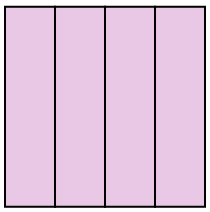

A. four-fourths
B. one-half
C. three-fourths

9)

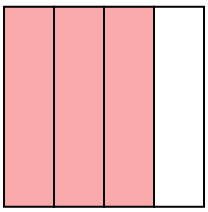

A. three-fourths
B. two-halves
C. four-quarters

Answers

1. _____
2. _____
3. _____
4. _____
5. _____
6. _____
7. _____
8. _____
9. _____

Naming Fractions

Name: **Answer Key**

Determine which letter best describes the shaded portion.

1)

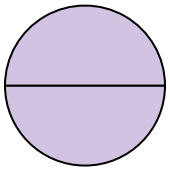

A. two-halves
B. four-fourths
C. two-fourths

2)

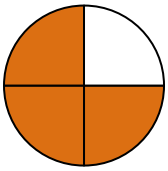

A. one-half
B. two-fourths
C. three-quarters

3)

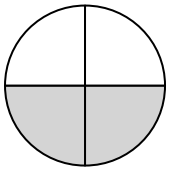

A. two-halves
B. three-fourths
C. two-fourths

4)

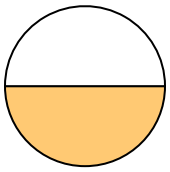

A. one-half
B. one-fourth
C. two-halves

5)

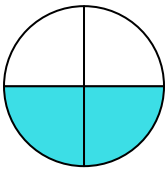

A. one-quarter
B. two-quarters
C. two-halves

6)

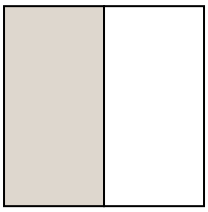

A. one-half
B. one-quarter
C. four-fourths

7)

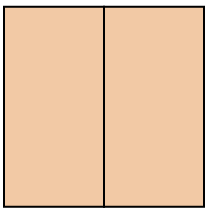

A. two-halves
B. three-quarters
C. one-fourth

8)

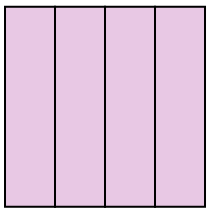

A. four-fourths
B. one-half
C. three-fourths

9)

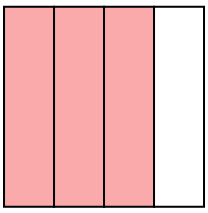

A. three-fourths
B. two-halves
C. four-quarters

Answers

1. A
2. C
3. C
4. A
5. B
6. A
7. A
8. A
9. A